CHAPTER 11		BLM 11.1.9
HANDOUT	**Depolarization and Repolarization of a Neuron**	

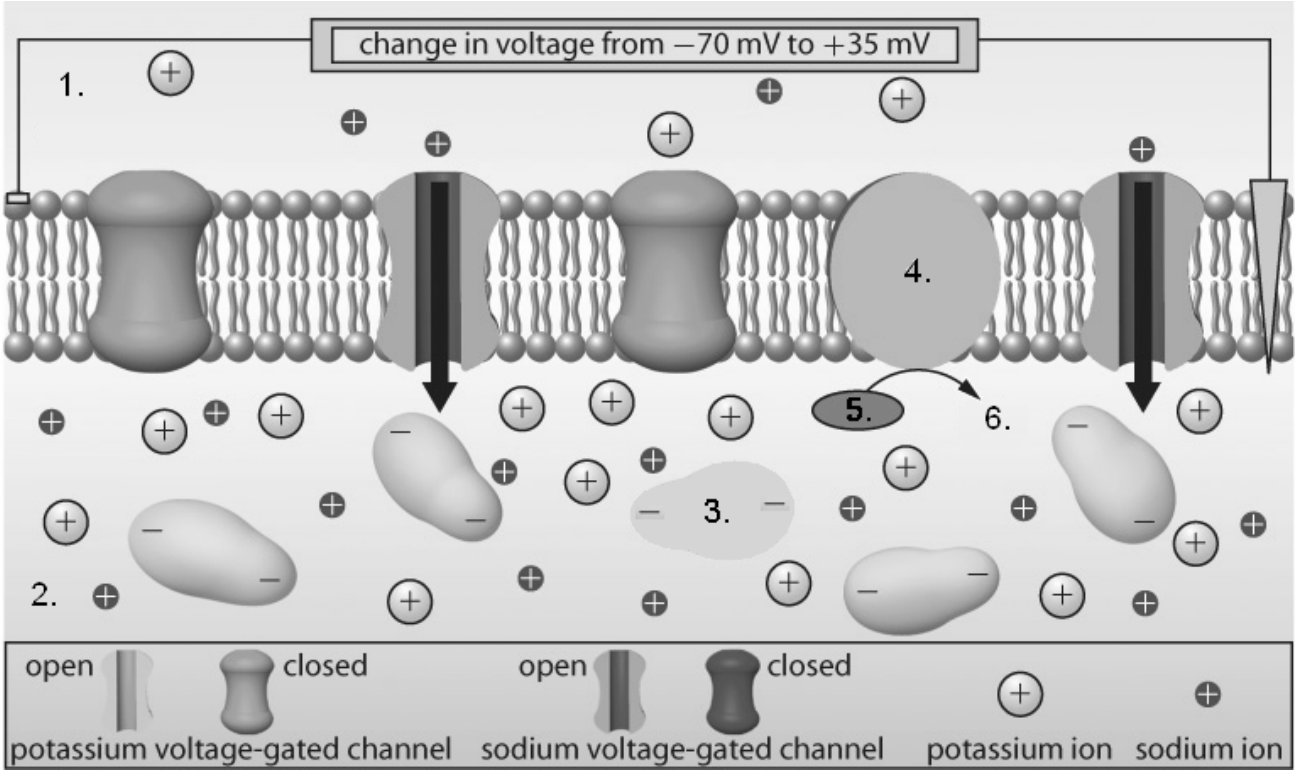

Label 1 through 6 on the following diagram.

1. _____
2. _____
3. _____
4. _____
5. _____
6. _____
7. _____

What is this process called?

_____

Copyright © 2007, McGraw-Hill Ryerson Limited, a Subsidiary of the McGraw-Hill Companies. All rights reserved.
This page may be reproduced for classroom use by the purchaser of this book without the written permission of the publisher.

Depolarization and Repolarization of a Neuron (cont'd)

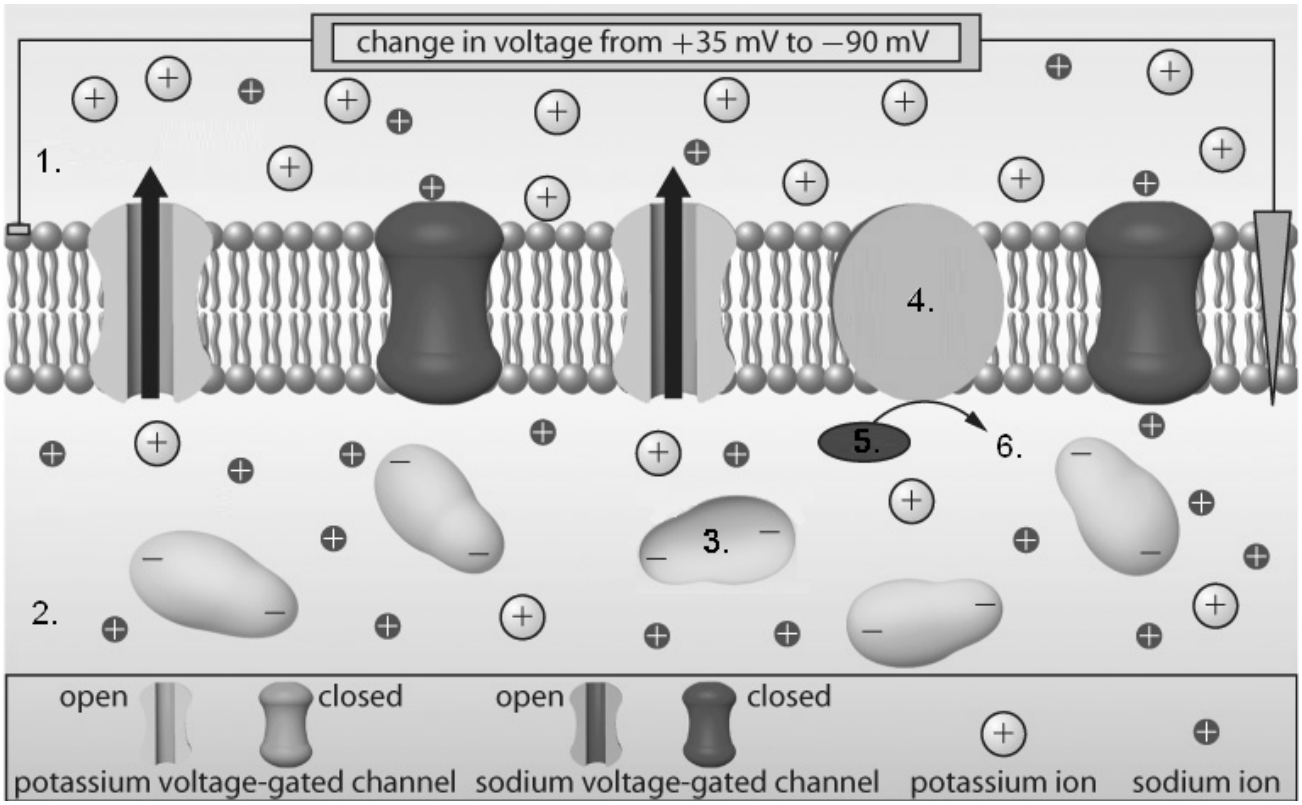

Label 1 through 6 on the following diagram.

1. _____
2. _____
3. _____
4. _____
5. _____
6. _____
7. _____

What is this process called?

_____

Copyright © 2007, McGraw-Hill Ryerson Limited, a Subsidiary of the McGraw-Hill Companies. All rights reserved.
This page may be reproduced for classroom use by the purchaser of this book without the written permission of the publisher.